Datum:	Name:	Klasse:	HSU

Jede Form hat ihren Platz

Finde die richtigen Koordinaten und zeichne die Gegenstände dort ein, wo sie hin gehören!

Regel: Gehe **zuerst** nach **rechts** und **dann** nach **oben**!

8								
7								
6								
5								
4								
3								
2								
1								
	1	2	3	4	5	6	7	8

1.	(2 / 7)	4.	(5 / 1)	7.	(4 / 1)
2.	(6 / 8)	5.	(3 / 5)	8.	(5 / 3)
3.	(1 / 4)	6.	(1 / 3)	9.	(6 / 6)