Drehsymmetrie – welche Figur ist drehsymmetrisch?

Figur	ja	nein	Anmerkung
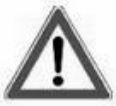			_____
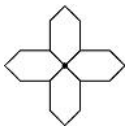			_____
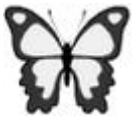			_____
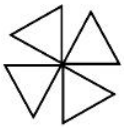			_____
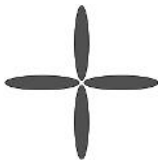			_____
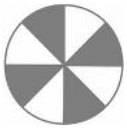			_____
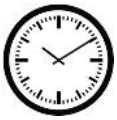			_____
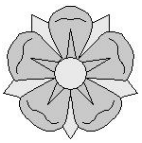			_____
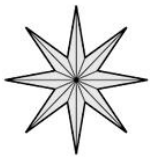			_____
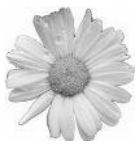			_____
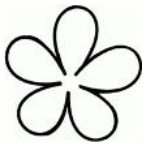			_____
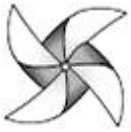			_____